Pie Charts Practice

1.

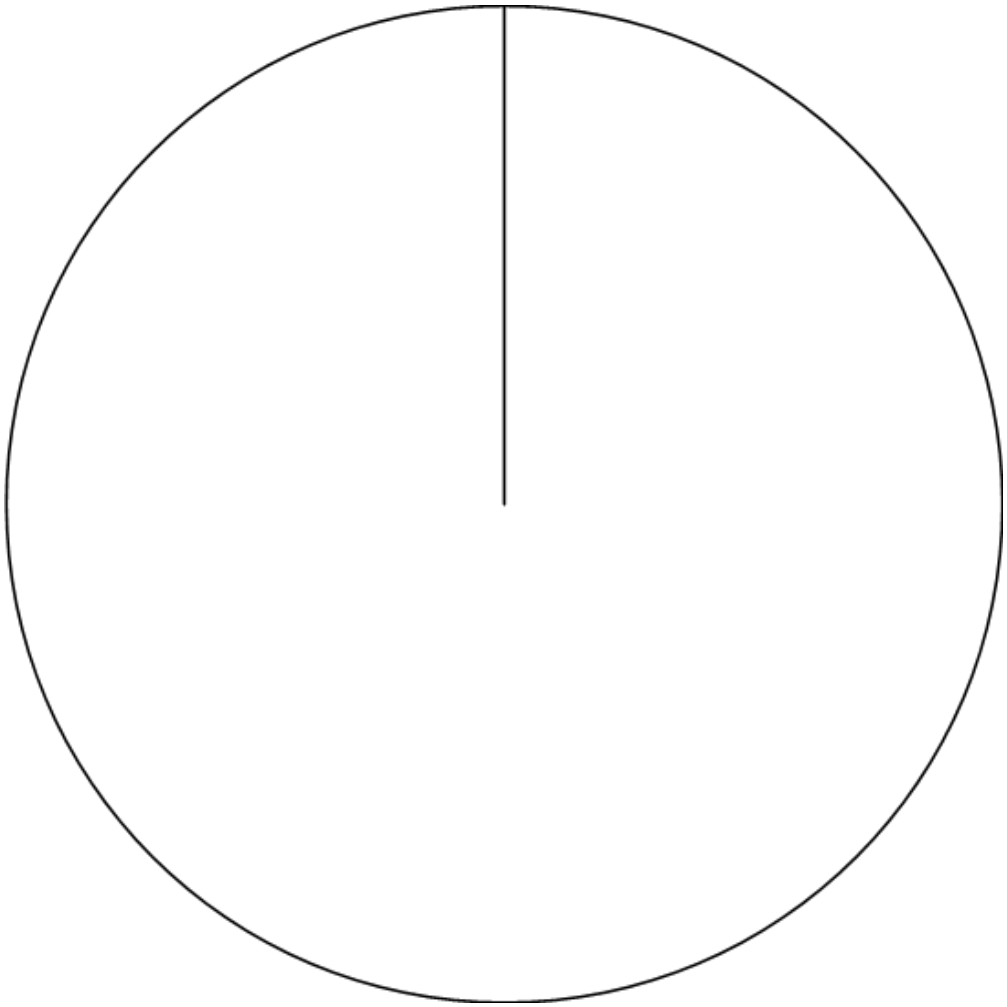

The table gives information about favourite pets for 30 children in a class.
   Complete the table and draw a pie chart to show the data.

Favourite pet	Frequency	Angle
Dog	10	
Cat	8	
Fish	7	
Other	5	

Pie Charts Practice

2.

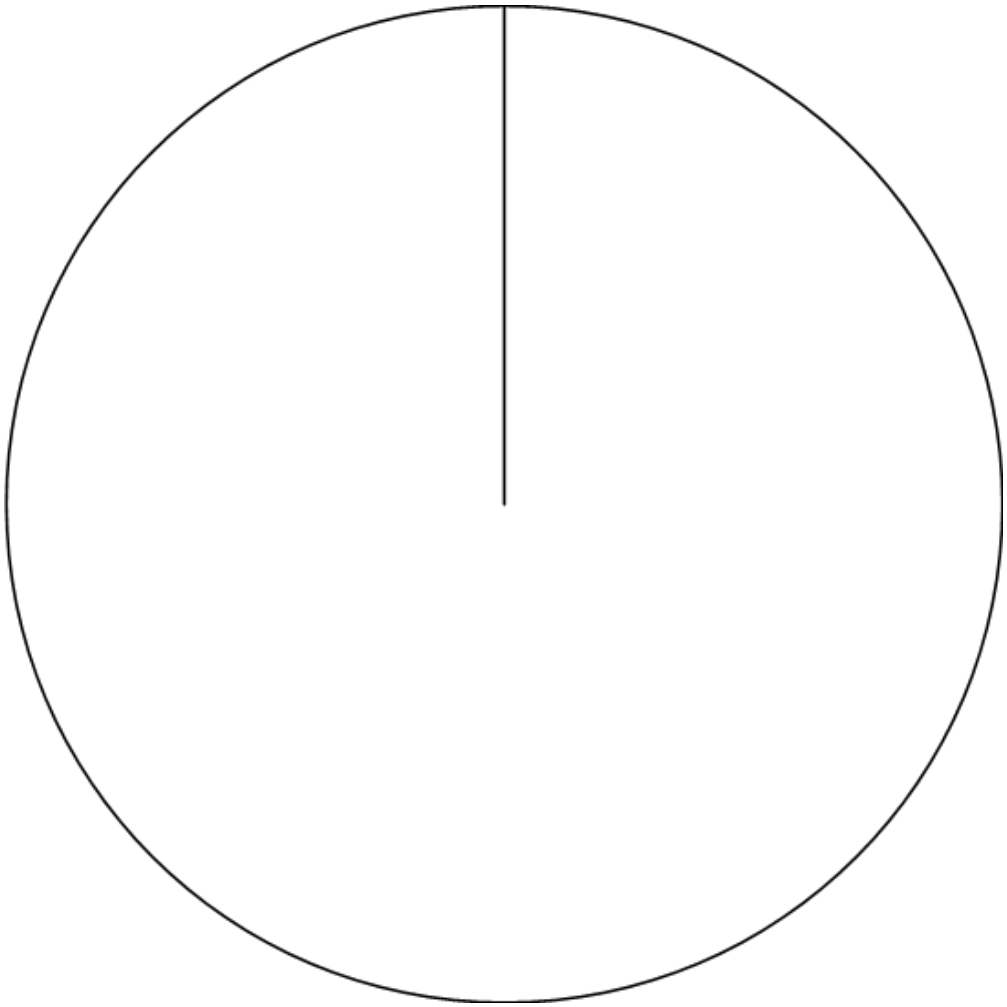

The table gives information about hair colour in a group of 20 people.
   Complete the table and draw a pie chart to show the data.

Hair colour	Frequency	Angle
Brown	7	
Blond	10	
Red	1	
Black	2	

Pie Charts Practice

3.

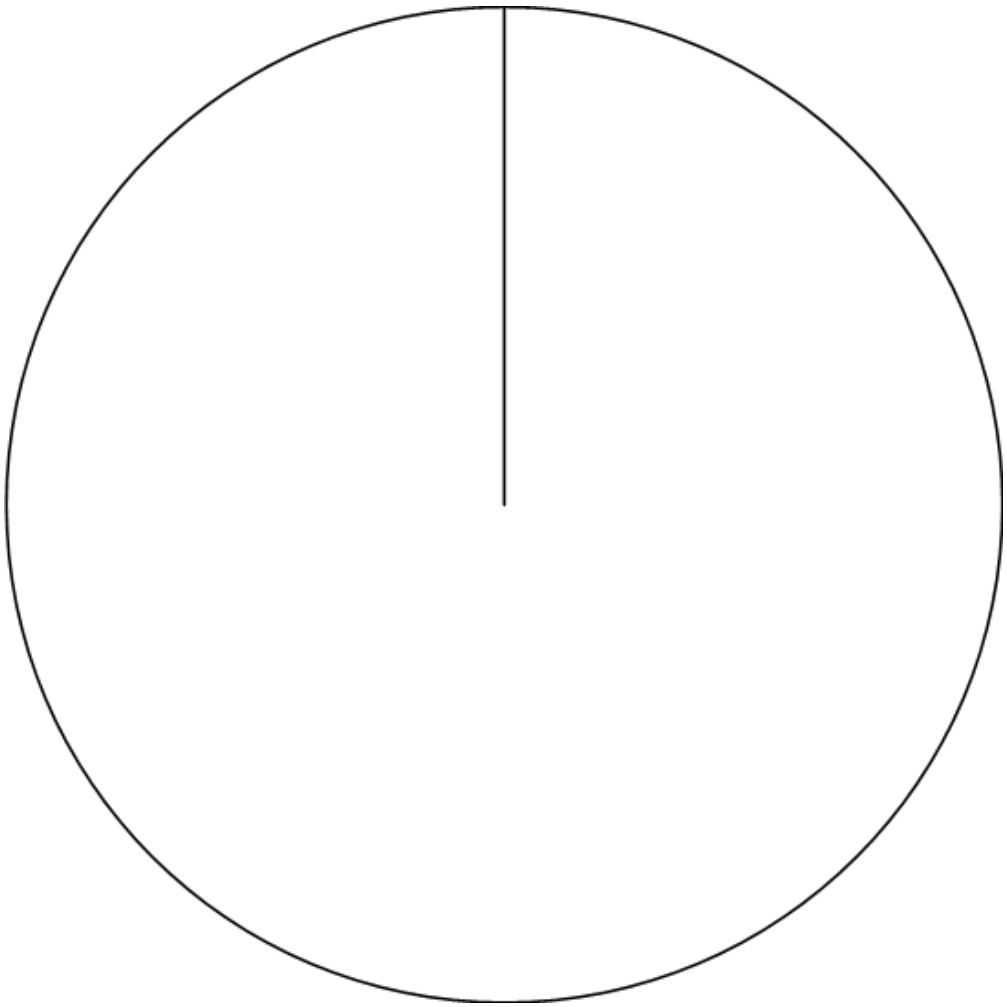

The table gives information about hot drinks sold in a café one day.
   Draw a pie chart to show the data.

Type of drink	Frequency	
Americano	21	
Latte	7	
Espresso	3	
Flat white	6	
Tea	23	

Pie Charts Practice

4.

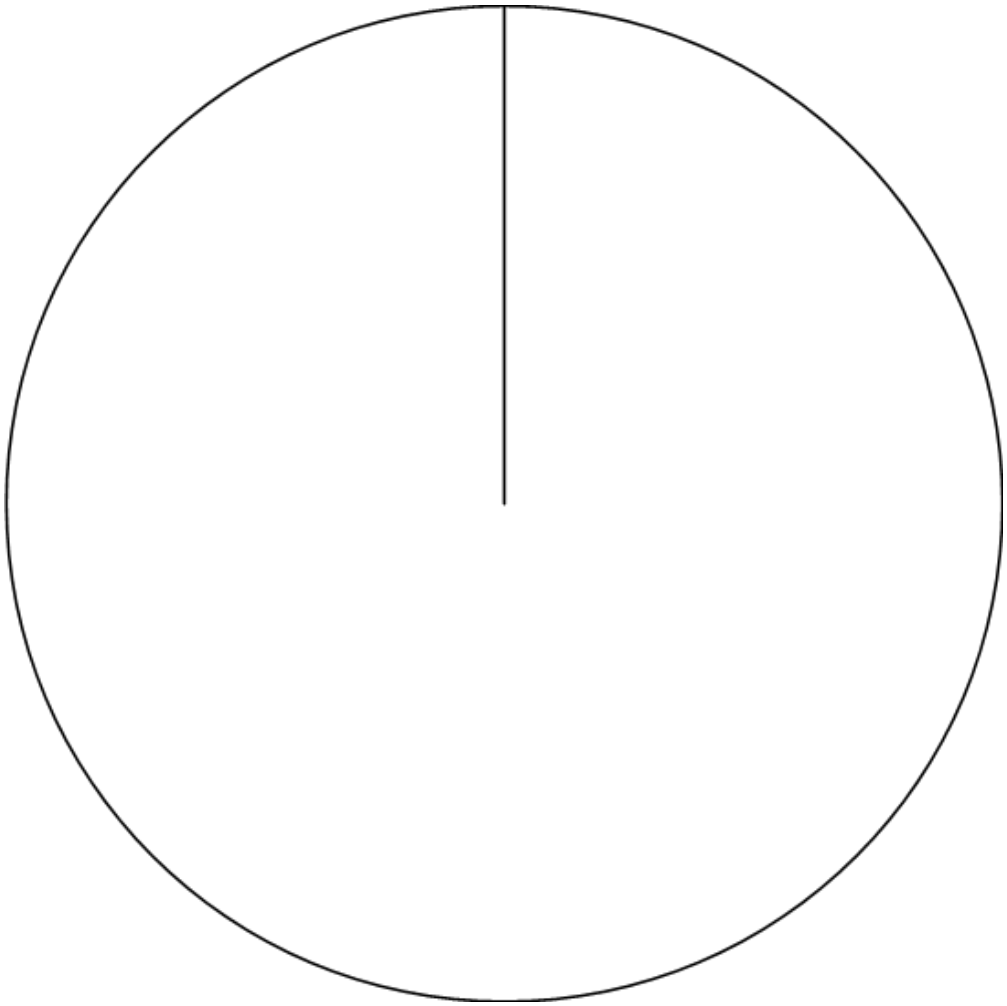

The table shows how many students are in each year in a school. Draw a pie chart to show the data.

School year	Frequency	
7	150	
8	132	
9	161	
10	155	
11	122	

Pie Charts Practice

5.

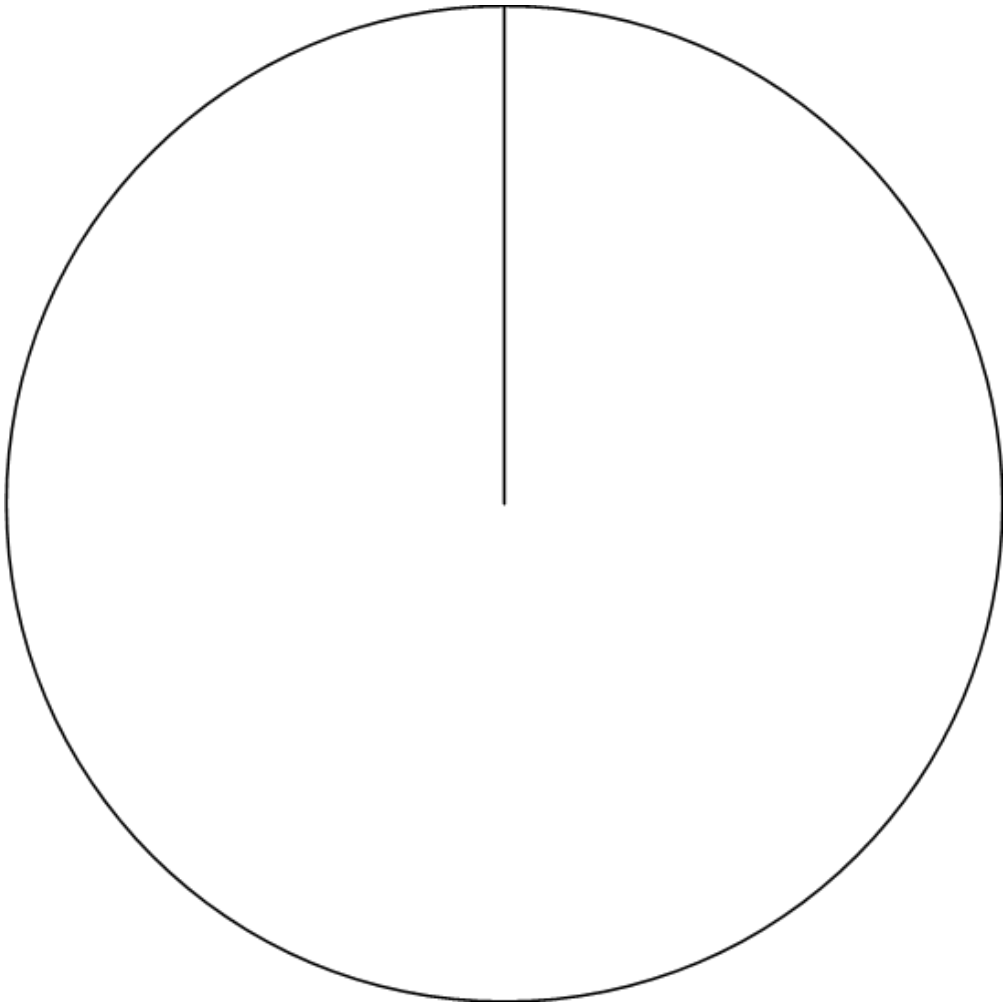

The table shows favourite subjects of the students in a school. Draw a pie chart to show the data.

Favourite subject	Frequency	
Maths	382	
English	234	
Science	292	
French	97	
History	204	
Other	231	

Pie Charts Practice

6.

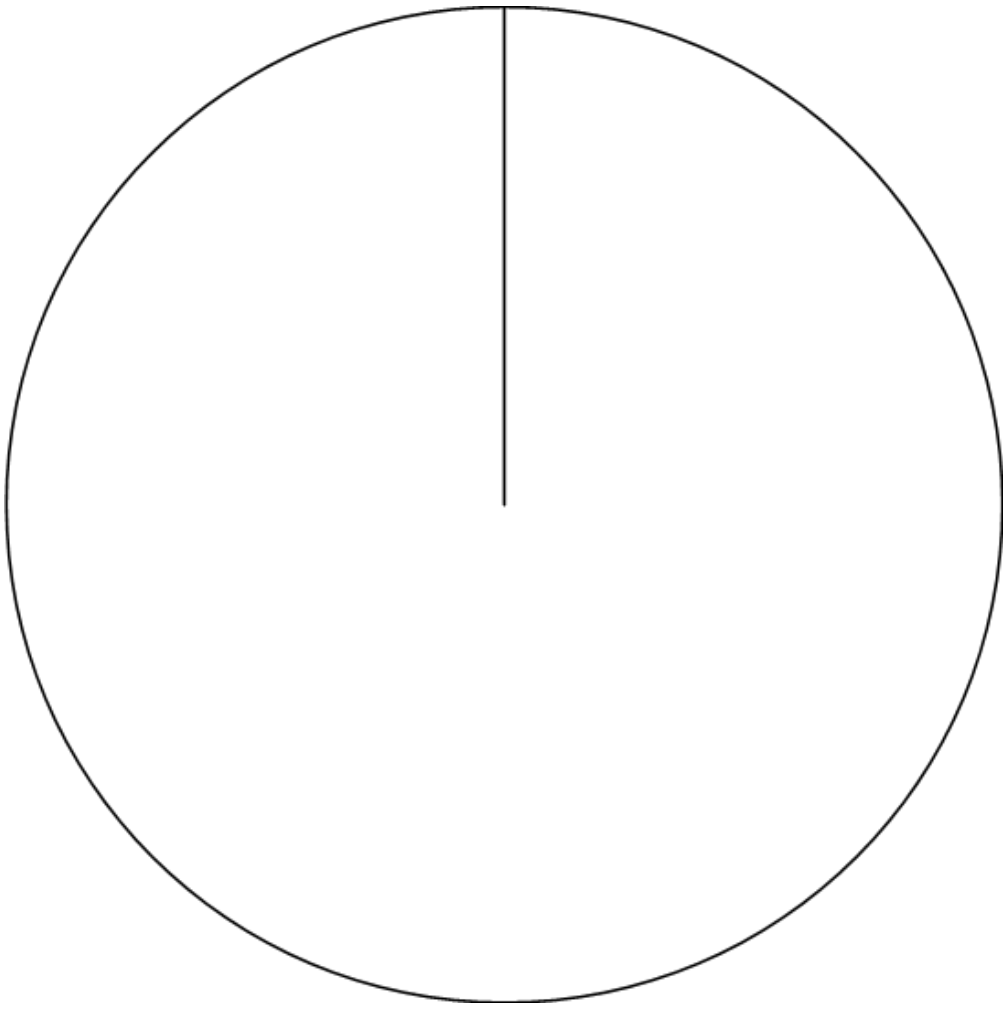

The table shows the number of cars of each colour in a car park. Draw a pie chart to show the data.

Car colour	Frequency	
Red	12	
Silver	99	
Blue	23	
Black	14	
White		
Other	27	
Total	180	