Measuring angles

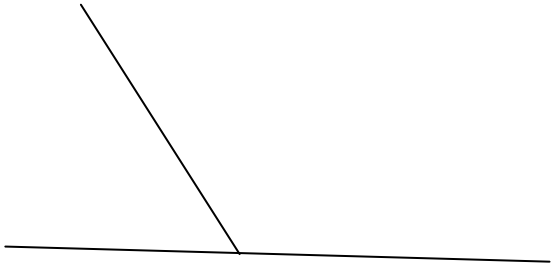

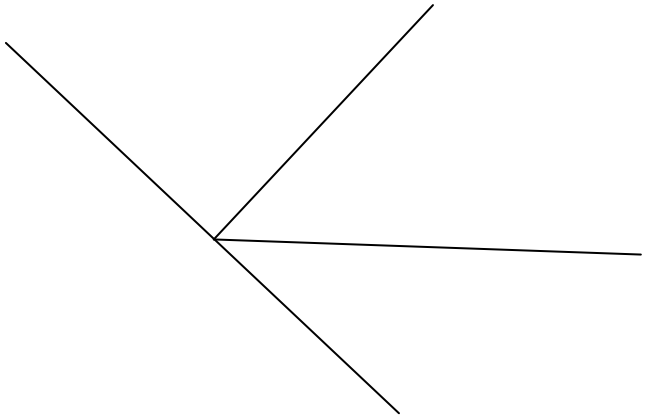

Measure the angles below and state what rule you think applies to each pair of diagrams

Rule:

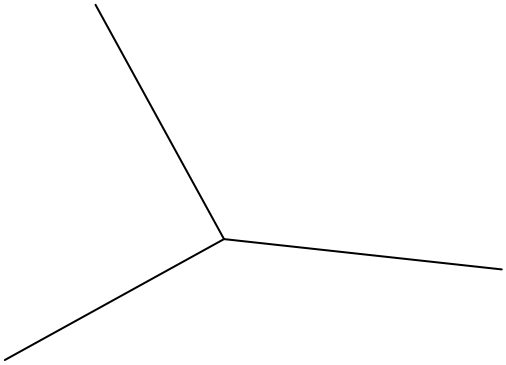

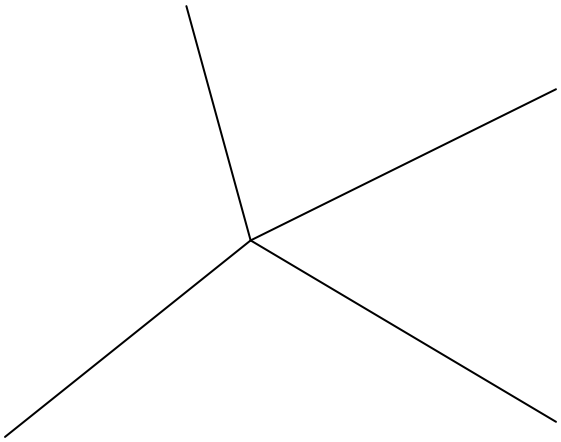

Rule:

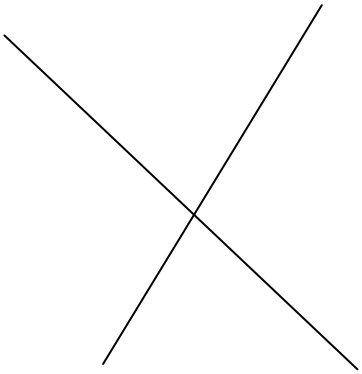

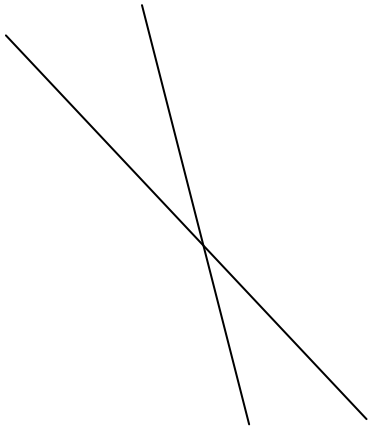

Rule: