Triangle construction

In your books, construct these triangles.

SAS triangle:

1.

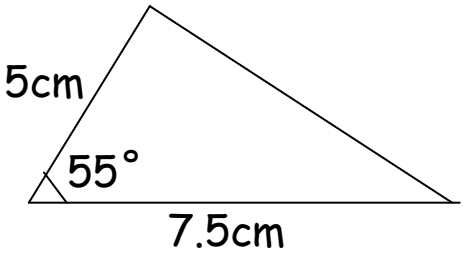

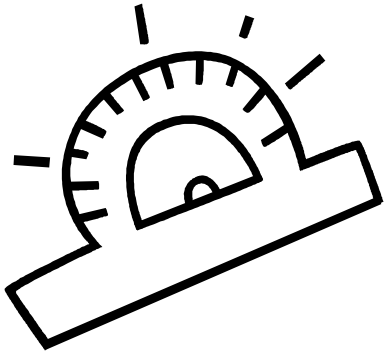

ASA triangles:

2.

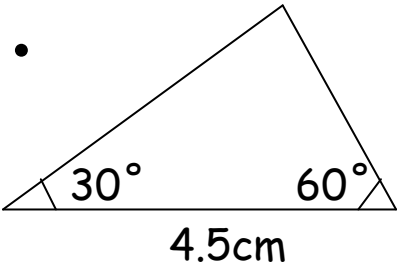

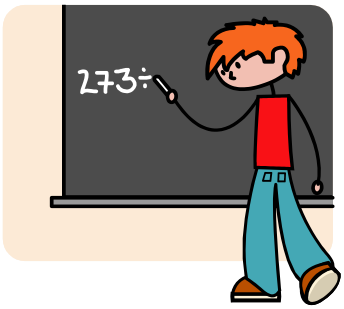

3. 75°, 7cm, 50°

SSS triangle:

4.

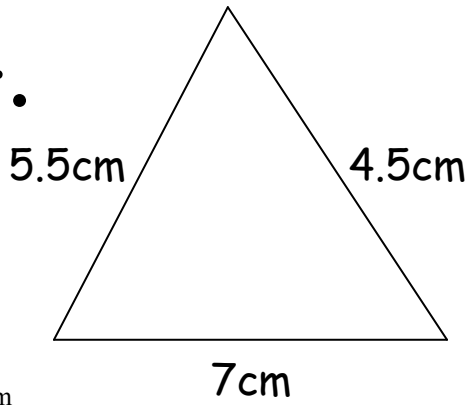